Two Bees Music School

Grade 5 Theory Revision

Write in the correct clef for each example to form a minor scale. Remember, the scale might be harmonic OR melodic and you can choose from the following clefs: Treble, Bass, Tenor & Alto:

1. 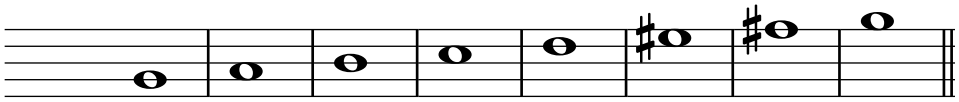

2. 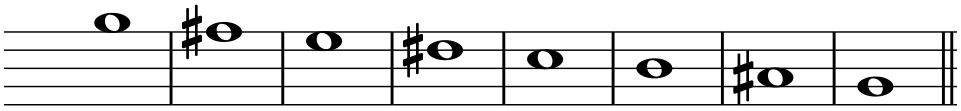

3. 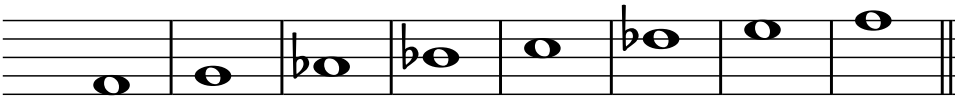

Describe the following intervals fully:

1. 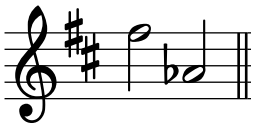

2. 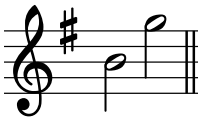

3. 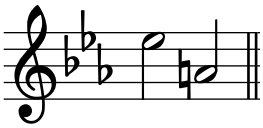

4. 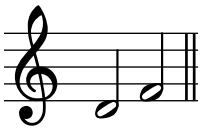

© 2020 Two Bees Music School | www.two-bees.co.uk | hello@two-bees.co.uk

Two Bees
Music School

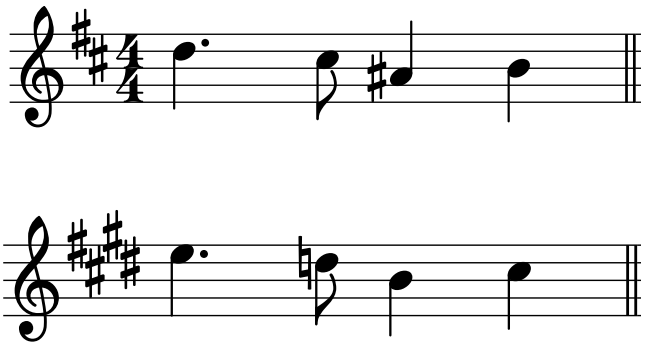

The following bar has been transposed up a major 2nd. There are some mistakes. Put a tick or cross under the key signature and each note to show whether it has been transposed correctly:

Describe fully the 3 chords below as I, II, IV or V and indicate the inversions using the letters a, b or c:

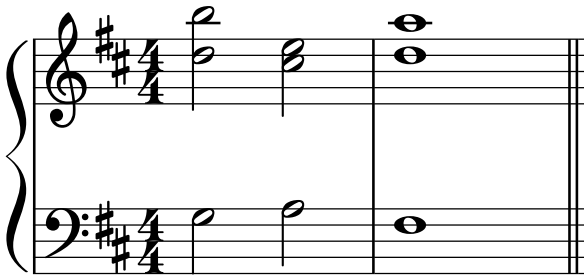

Indicate suitable chords for the two cadences below and state each type of cadence:

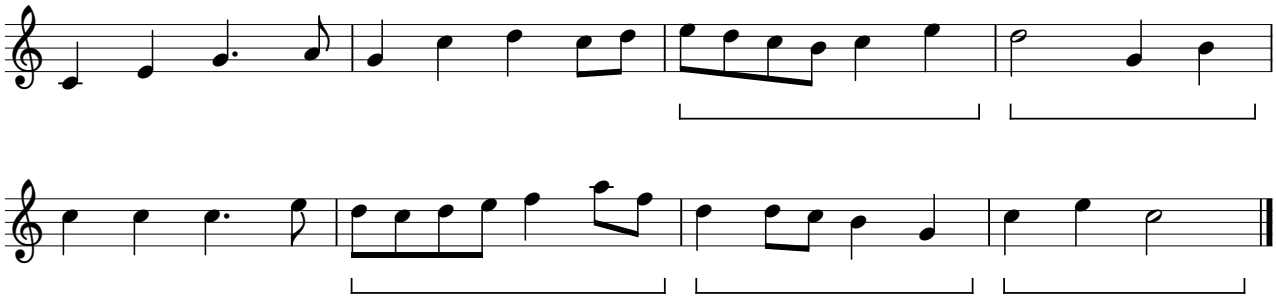

© 2020 Two Bees Music School | www.two-bees.co.uk | hello@two-bees.co.uk

Two Bees
Music School

ANSWERS:

Scales
1. Alto Clef (A melodic minor)
2. Bass Clef (B harmonic minor)
3. Treble Clef (F harmonic minor)

Intervals
1. Augmented 6th
2. Minor 6th
3. Diminished 5th
4. Minor 3rd

Transposition
yes, yes, no, no, yes

Chords
IVa, Va, Ib

Cadences
Cadence 1 - Imperfect (I, V)
Cadence 2 - Perfect (II, V, I)

© 2020 Two Bees Music School | www.two-bees.co.uk | hello@two-bees.co.uk